TEACHER LETTER

Money Minute

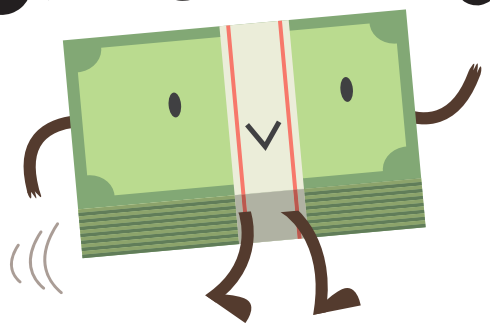

Dear Educator,

Money skills are one of those things that could always use some reinforcement. With that in mind, we specially designed these Money Minutes for students in grades 2 and 3 for use after instruction. We've included five worksheets here so you have enough to take you through a full school week. Each day, the problems follow the same format but get progressively more challenging. Here are some ideas for how to use them:

1. **Whole-group practice:** Put a worksheet up on your interactive whiteboard and work together to solve the problems.

2. **Entry task:** As you transition into your math block, use this daily task to get kids focused.

3. **Small-group work:** This can be a great intervention for students who need support with money skills.

4. **Homework:** Send this as at-home practice!

Enjoy,

Your friends at WeAreTeachers
and Regions Next Step

WE ARE TEACHERS

REGIONS NEXT STEP FOR STUDENTS

Money Minute #1

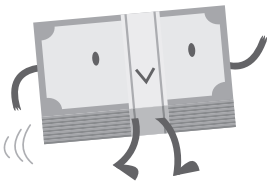

Worksheet 1

Name: _____ Date: _____

1.

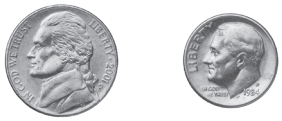

Which has the same value as 10 pennies? Circle it.

2.

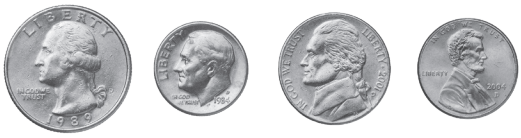

Add the coins.

_____ ¢

3. Which is greater, 1 quarter or 2 dimes?

_____

4. Show one way to make 15¢.

5. A puffy unicorn sticker costs 29¢. Do you have enough money to buy it?

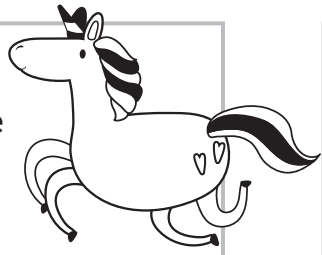

_____

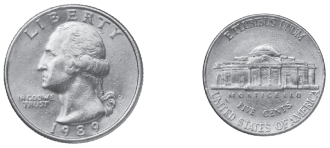

6. 35¢ + 23¢ = _____

7.

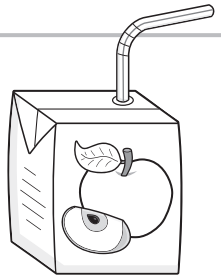

$1.40
+ $0.47

8. A juice box costs 79¢. You pay with a dollar bill. What is your change?

_____

© WeAreTeachers.com and Regions Next Step for Students. Regions Bank. Member FDIC.

Money Minute #2

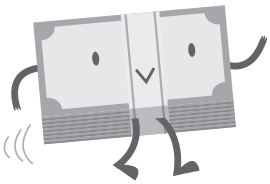

Worksheet 2

Name: _____ Date: _____

1.

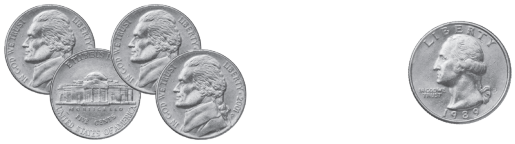

Which has the same value as 25 pennies?

2.

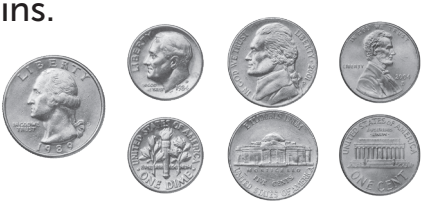

Add the coins.

_____ ¢

3. Which is greater, 3 dimes or 3 nickels?

_____

4. Show one way to make 49¢.

5. An ice cream eraser costs 50¢. Do you have enough money to buy it?

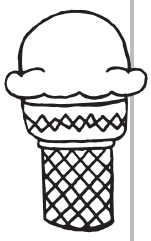

_____

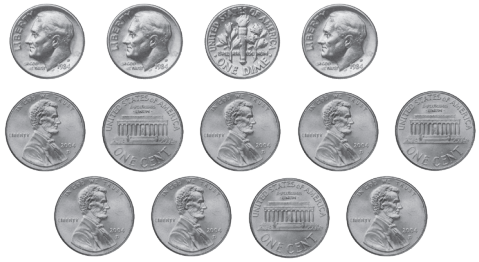

6. 48¢ + 18¢ = _____

7.

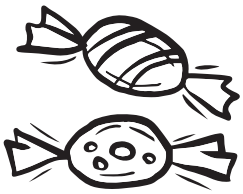

$1.09
+ $0.86

8. Each piece of candy costs 20¢. How many can you buy with $1?

_____

© WeAreTeachers.com and Regions Next Step for Students. Regions Bank. Member FDIC.

Money Minute #3

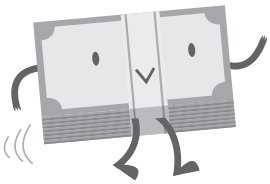

Name: _____ Date: _____

1.

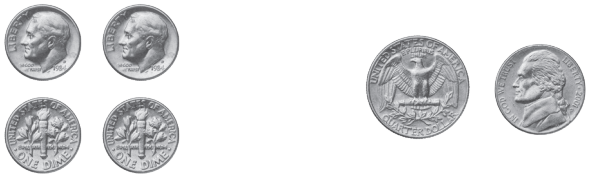

Which has the same value as 40 pennies?

2.

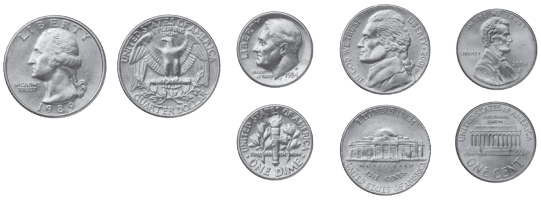

Add the coins.

_____ ¢

3. Which is greater, 3 quarters or 99 pennies?

_____

4. Show one way to make 80¢.

5. A toy car costs 99¢. Do you have enough money to buy it?

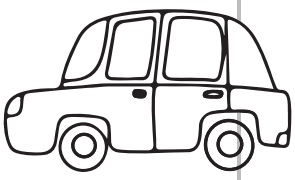

_____

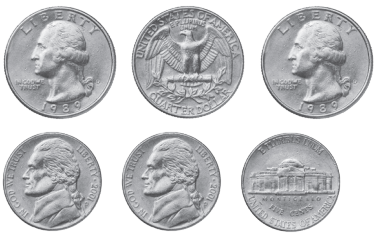

6. 59¢ + 31¢ = _____

7.

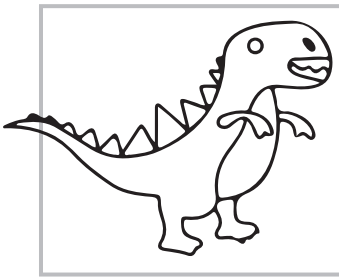

$1.65
+ $0.55

8. How many squishy dinosaurs can you buy with $3 if squishy dinosaurs cost 88¢ each?

_____

© WeAreTeachers.com and Regions Next Step for Students. Regions Bank. Member FDIC.

Money Minute #4

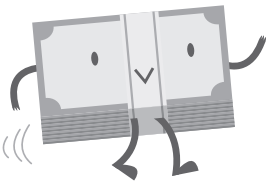

Name: _____ Date: _____

1.

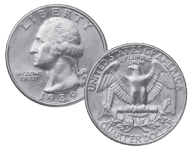

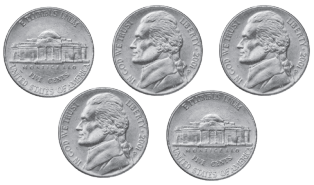

Which has the same value as 25 pennies?

2.

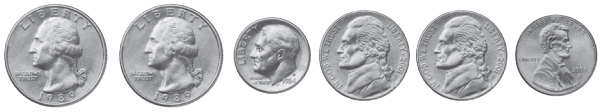

Add the coins.

_____ ¢

3. Which is greater, 1 quarter and 1 dime or 2 dimes and 2 nickels?

_____

4. Show one way to make $1.05.

5. A candy bar costs $1.29. Do you have enough money to buy it?

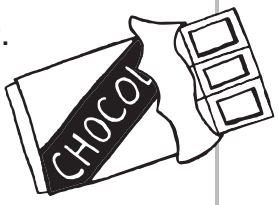

_____

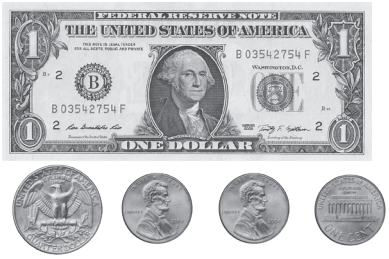

6. 75¢ – 54¢ = _____

7.

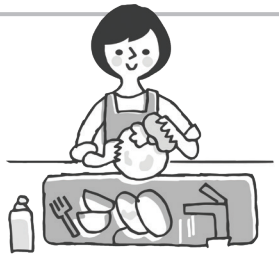

$1.37
– $1.20

8. If you make $1.50 a day washing dishes, how much will you have after 3 days?

_____

© WeAreTeachers.com and Regions Next Step for Students. Regions Bank. Member FDIC.

Money Minute #5

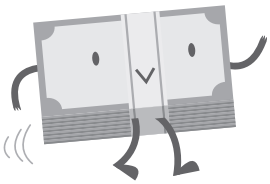

Worksheet 5

Name: _____ Date: _____

1. Which has the same value as 75 pennies?

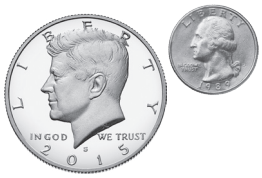

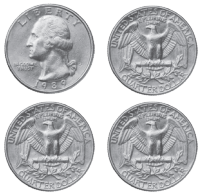

2.

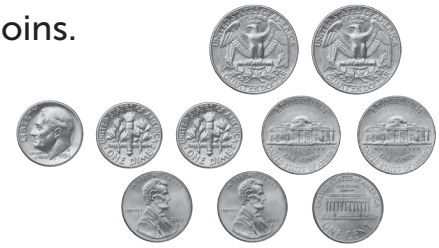

Add the coins.

_____ ¢

3. Which is greater, 1 half-dollar and 3 nickels or 1 quarter and 3 dimes?

_____

4. Show one way to make $1.68.

5. A cat key chain costs $1.50. Do you have enough money to buy it?

_____

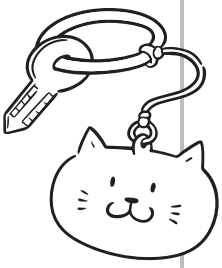

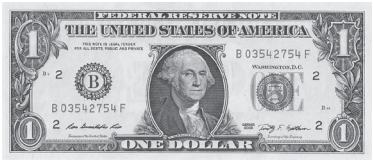

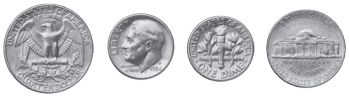

6. 50¢ – 22¢ = _____

7.

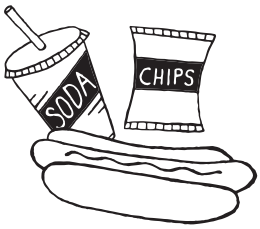

$1.90
– $0.33

8. You have $10 for lunch. You buy a hot dog for $3, chips for $2, and a drink for $2. How much do you have left for dessert?

_____

© WeAreTeachers.com and Regions Next Step for Students. Regions Bank. Member FDIC.

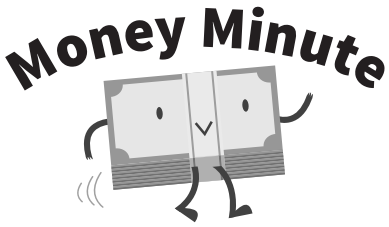

Answer Key

Money Minute #1

1. Dime
2. 41¢
3. 1 quarter
4. Multiple answers (ex: 1 dime and 1 nickel)
5. Yes
6. 58¢
7. $1.87
8. 21¢

Money Minute #2

1. Quarter
2. 57¢
3. 3 dimes
4. Multiple answers (ex. 1 quarter, 2 dimes, 4 pennies)
5. No
6. 66¢
7. $1.95
8. 5

Money Minute #3

1. 4 dimes
2. 82¢
3. 99 pennies
4. Multiple answers (ex: 3 quarters, 1 nickel)
5. No
6. 90¢
7. $2.20
8. 3

Money Minute #4

1. 5 nickels
2. 71¢
3. 1 quarter and 1 dime
4. Multiple answers (ex: 1 dollar bill and 1 nickel)
5. No
6. 21¢
7. 17¢
8. $4.50

Money Minute #5

1. 1 half-dollar and 1 quarter
2. 93¢
3. 1 half-dollar and 3 nickels
4. Multiple answers (ex: 1 dollar bill, 2 quarters, 1 dime, 1 nickel, 3 pennies)
5. Yes
6. 28¢
7. $1.57
8. $3

© WeAreTeachers.com and Regions Next Step for Students. Regions Bank. Member FDIC.